Number Sense Workbook 1

Supplementary Worksheet 30

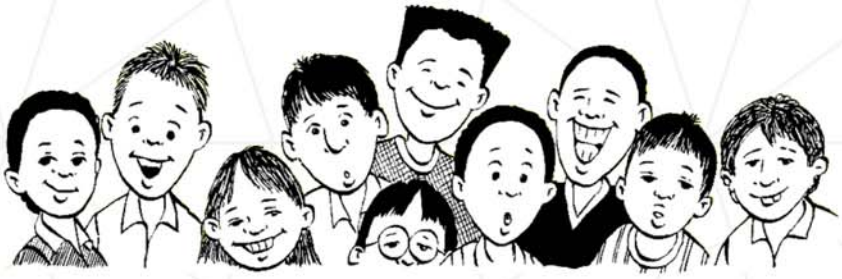

1.

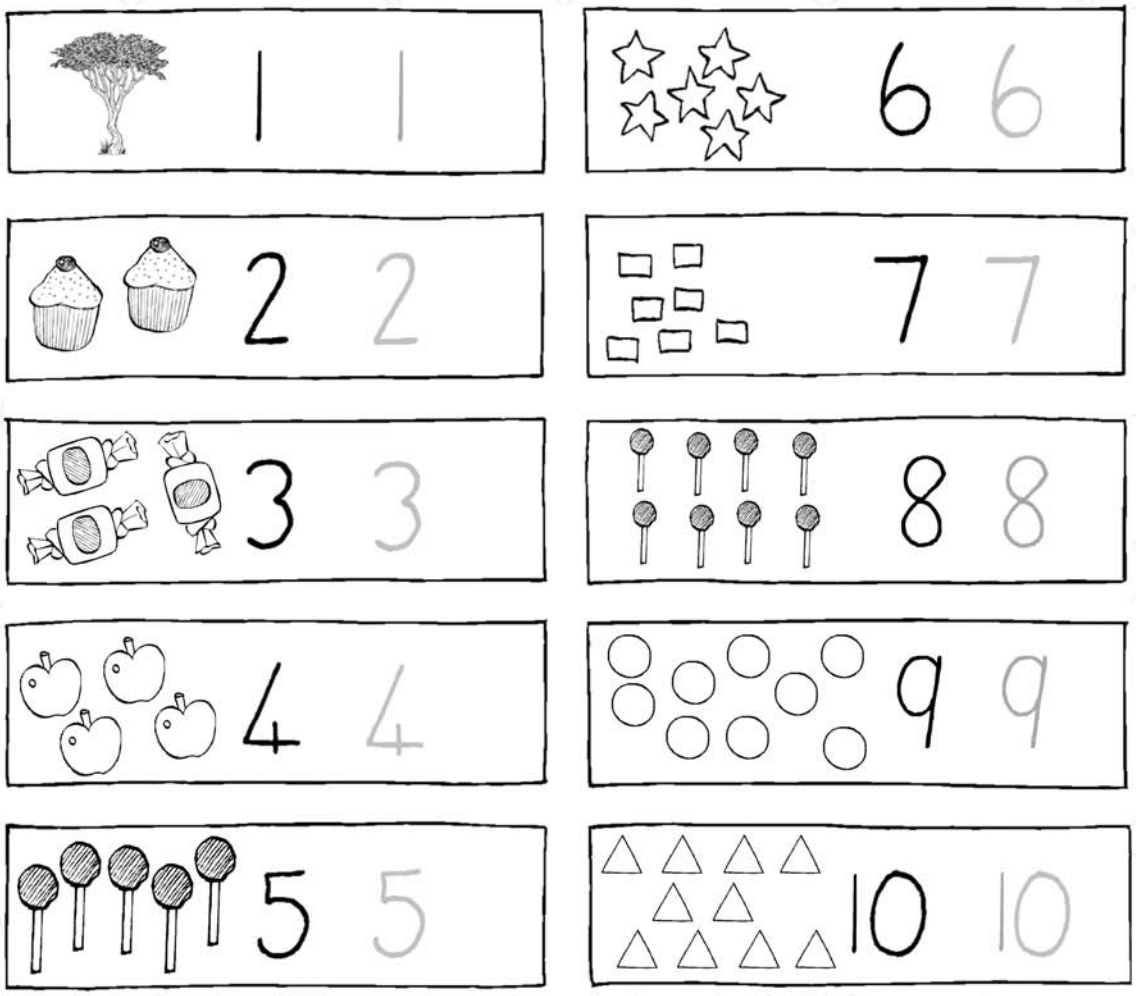

Trace the numbers.

2. Trace.

2 2 2 2 2 2 2 2 2 2 2

3 3 3 3 3 3 3 3 3 3 3

4 4 4 4 4 4 4 4 4 4 4

5 5 5 5 5 5 5 5 5 5 5

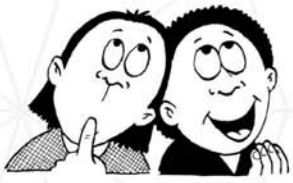

Supplementary worksheets for use with the Number Sense Workbook Series www.numbersense.co.za
© 2014 Brombacher and Associates.
These worksheets may be photocopied for children by teachers using the workbooks in their class.

Number Sense Workbook 1

Supplementary Worksheet 31

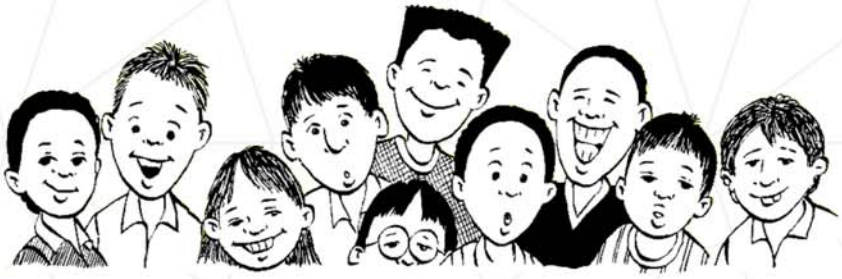

1.

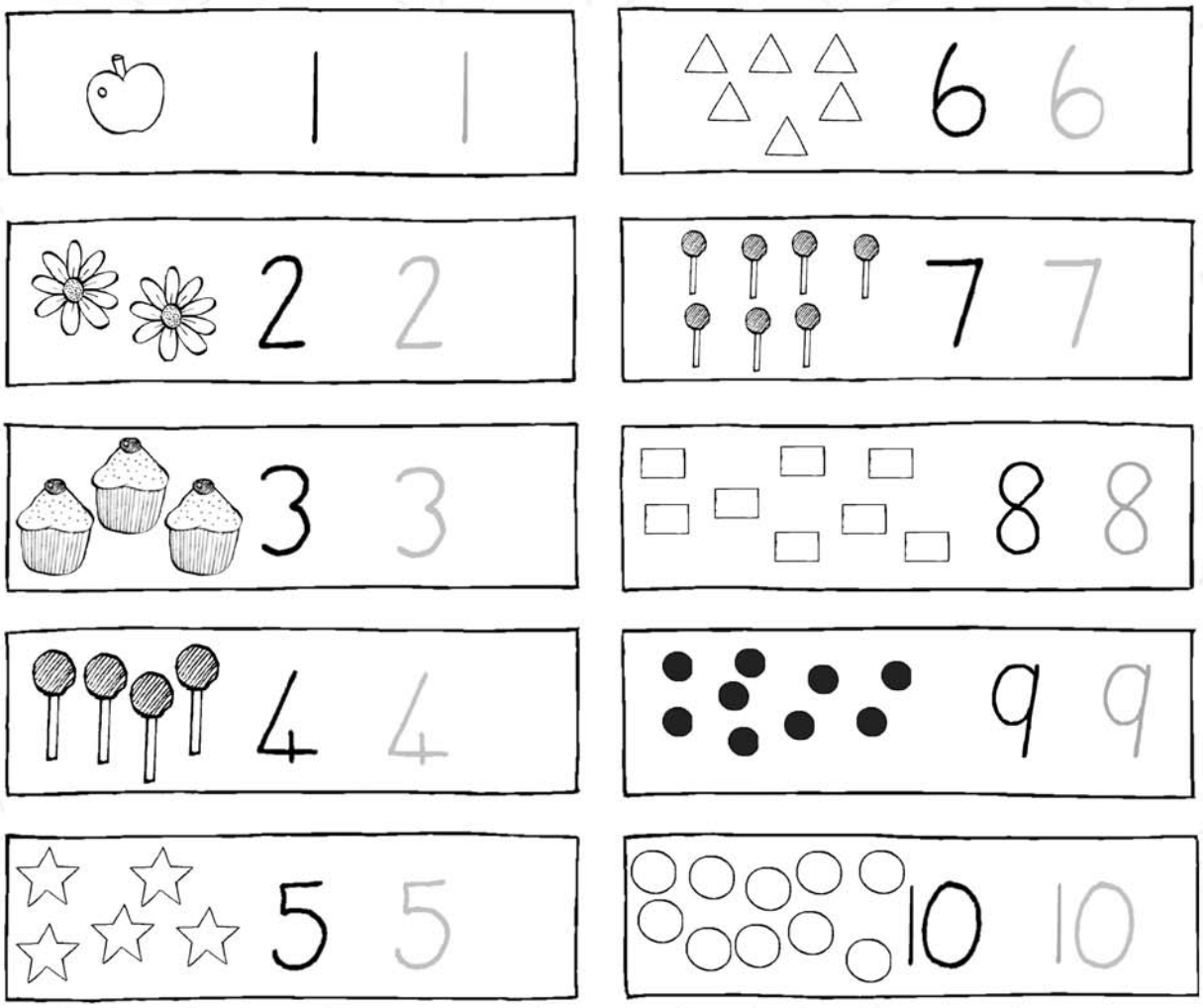

Trace the numbers.

2. Trace.

6 6 6 6 6 6 6 6 6 6

7 7 7 7 7 7 7 7 7 7

8 8 8 8 8 8 8 8 8 8

9 9 9 9 9 9 9 9 9 9

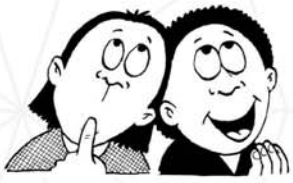

Supplementary worksheets for use with the Number Sense Workbook Series www.numbersense.co.za
© 2014 Brombacher and Associates.
These worksheets may be photocopied for children by teachers using the workbooks in their class.

Number Sense Workbook 1

Supplementary Worksheet 32

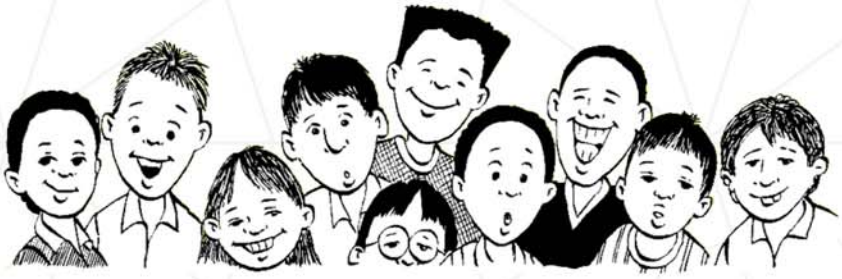

1. Count and circle the number.

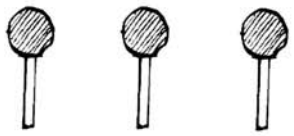 1 2 3 4 5	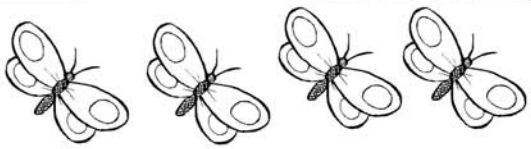 1 2 3 4 5
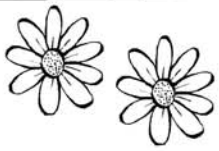 1 2 3 4 5 6	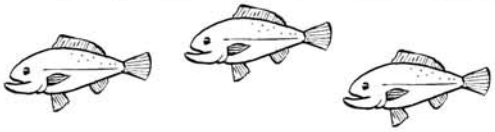 1 2 3 4 5 6
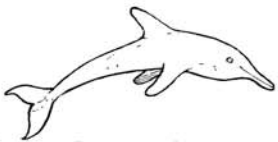 1 2 3 4 5 6	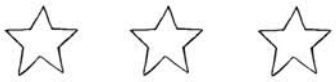 1 2 3 4 5 6
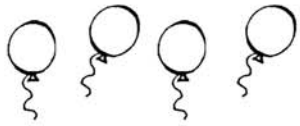 1 2 3 4 5	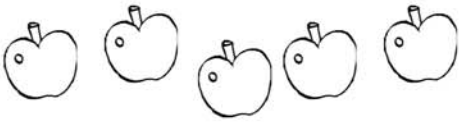 1 2 3 4 5
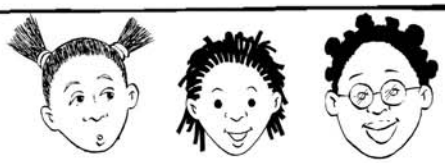 1 2 3 4 5 6	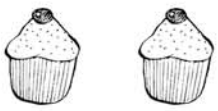 1 2 3 4 5 6
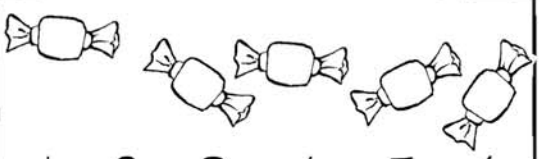 1 2 3 4 5 6	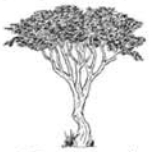 1 2 3 4 5 6

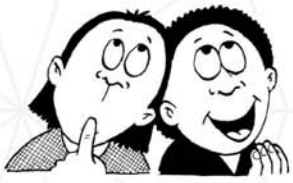

Supplementary worksheets for use with the Number Sense Workbook Series www.numbersense.co.za
© 2014 Brombacher and Associates.
These worksheets may be photocopied for children by teachers using the workbooks in their class.

Number Sense Workbook 1

Supplementary Worksheet 33

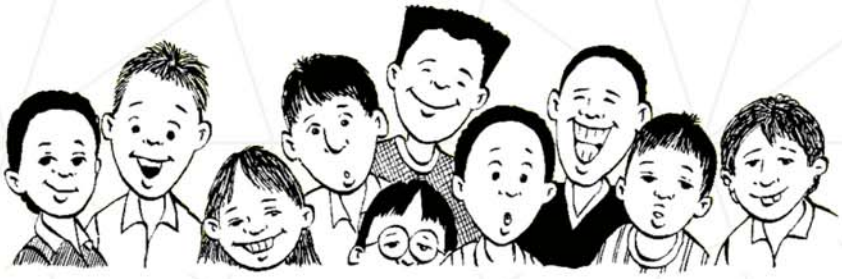

1.

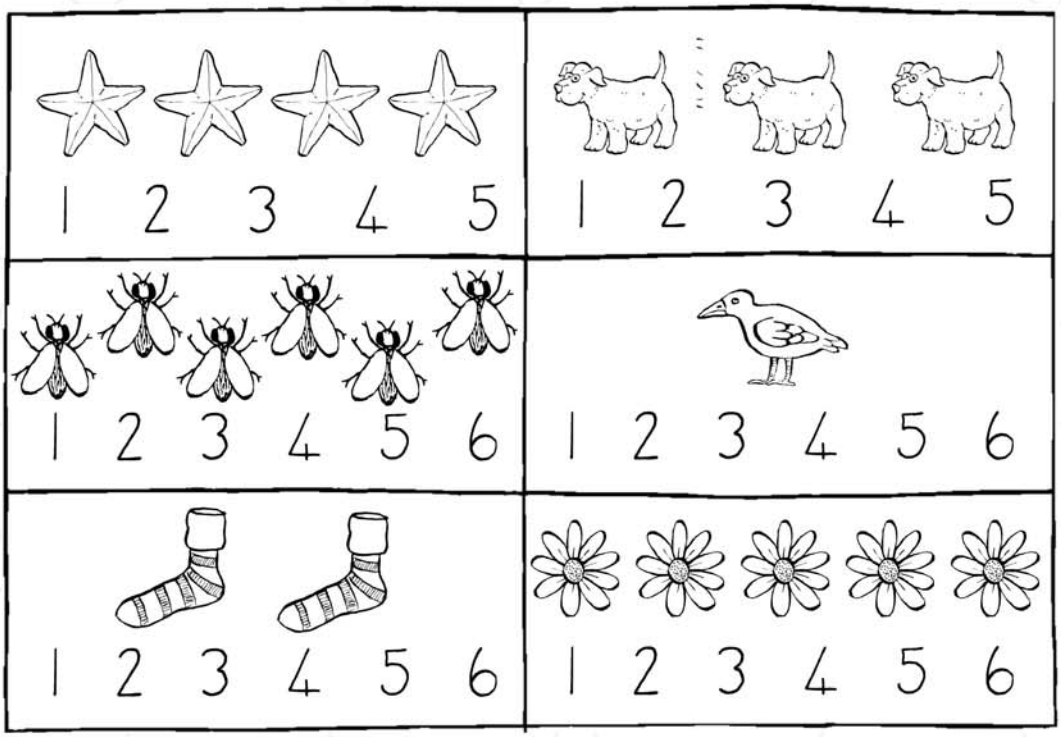

Count and circle the number.

2.

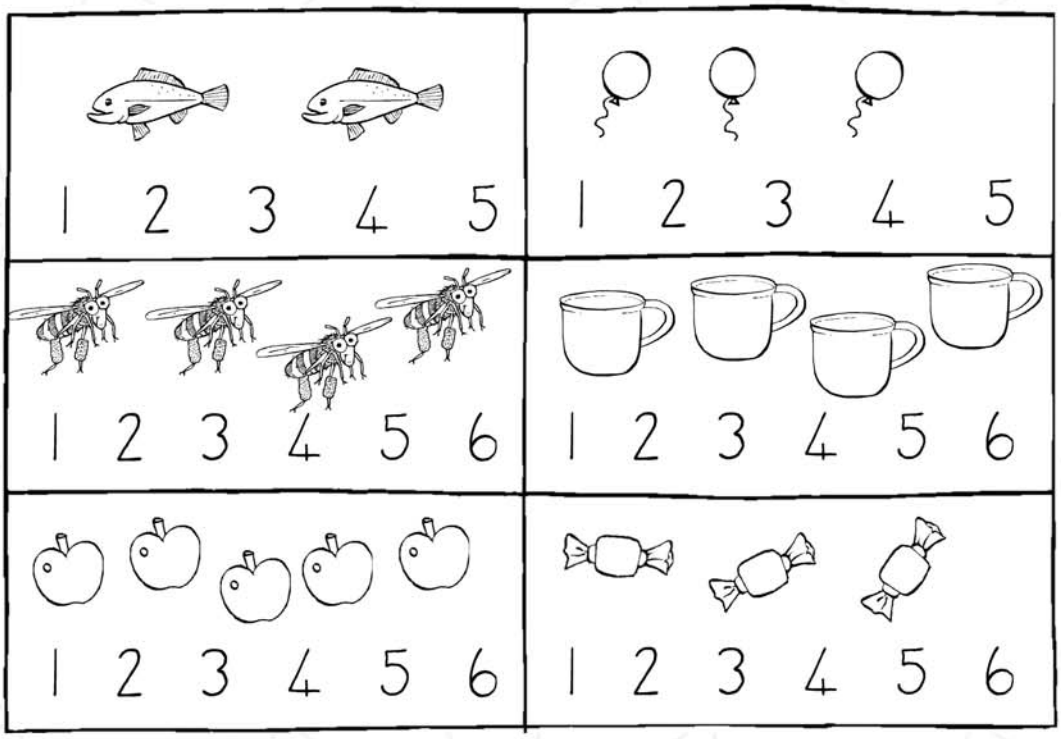

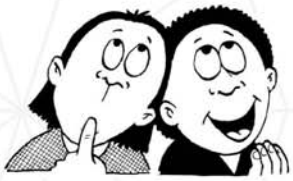

Count and circle the number.

Supplementary worksheets for use with the Number Sense Workbook Series www.numbersense.co.za
© 2014 Brombacher and Associates.
These worksheets may be photocopied for children by teachers using the workbooks in their class.

Number Sense Workbook 1

Supplementary Worksheet 34

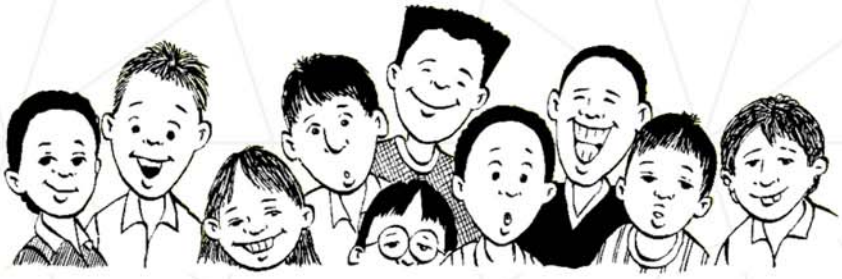

1. Count and circle the number.

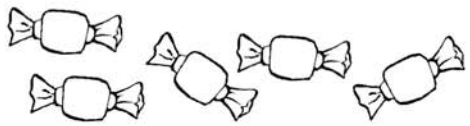 1 2 3 4 5 6	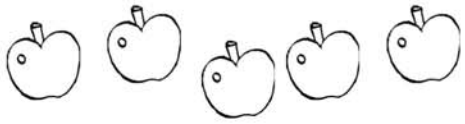 1 2 3 4 5 6
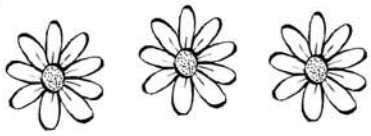 1 2 3 4 5 6	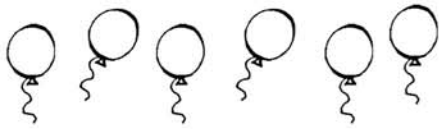 1 2 3 4 5 6
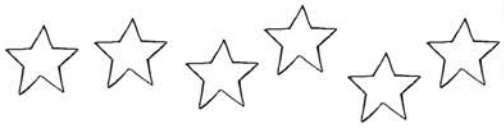 1 2 3 4 5 6	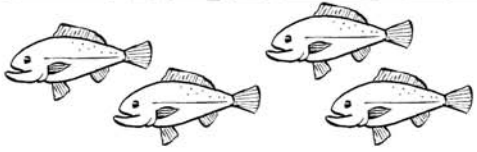 1 2 3 4 5 6
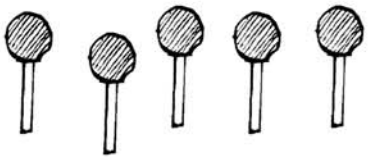 1 2 3 4 5 6	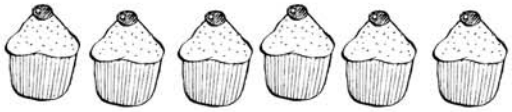 1 2 3 4 5 6
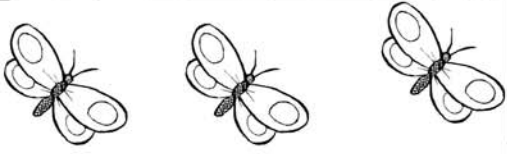 1 2 3 4 5 6	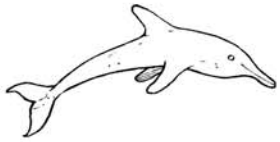 1 2 3 4 5 6
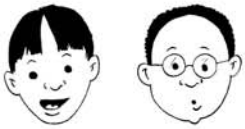 1 2 3 4 5 6	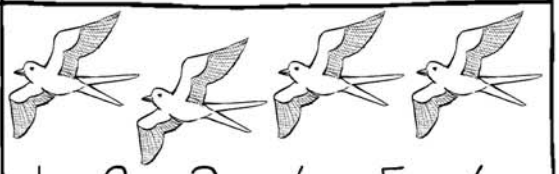 1 2 3 4 5 6

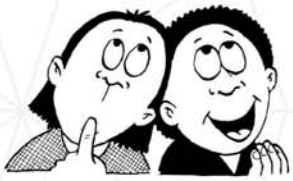

Supplementary worksheets for use with the Number Sense Workbook Series www.numbersense.co.za
© 2014 Brombacher and Associates.
These worksheets may be photocopied for children by teachers using the workbooks in their class.

Number Sense Workbook 1

Supplementary Worksheet 35

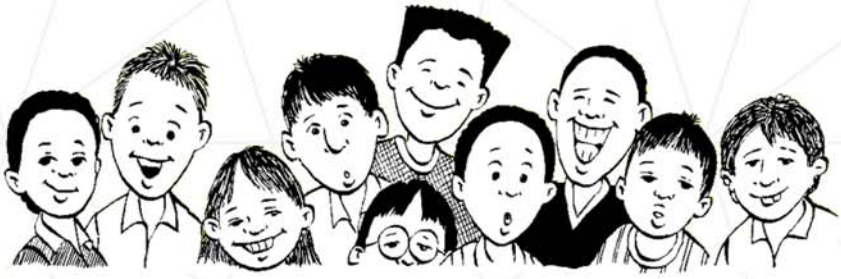

1.

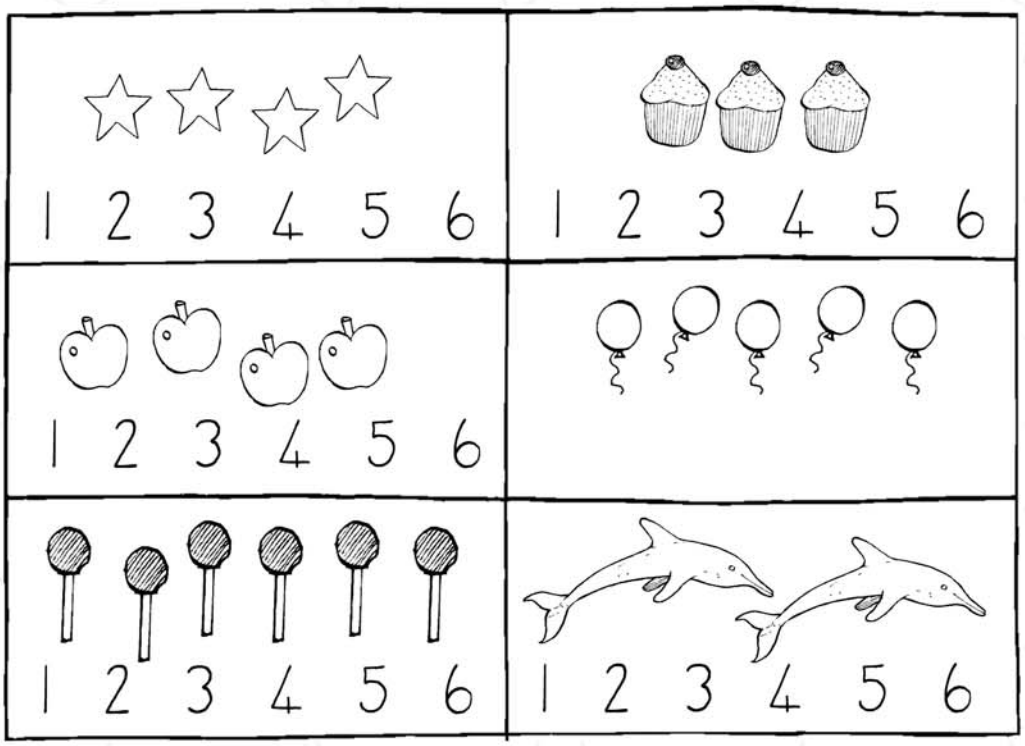

Count and circle the number.

2.

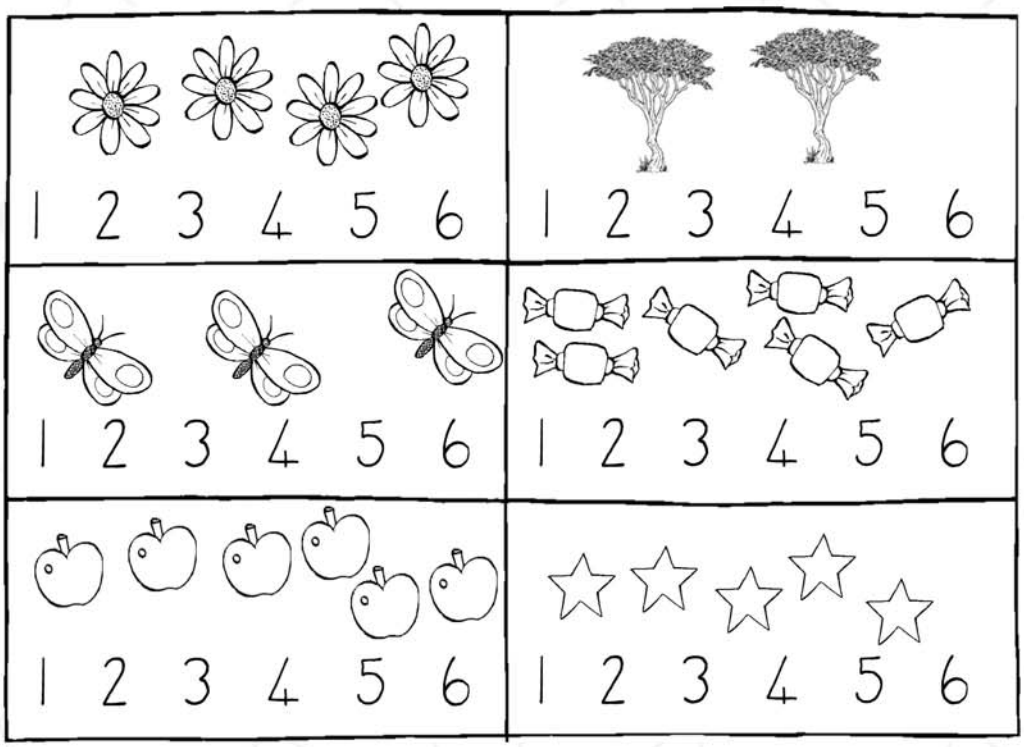

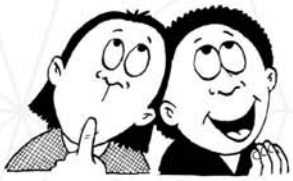

Count and circle the number.

Supplementary worksheets for use with the Number Sense Workbook Series www.numbersense.co.za
© 2014 Brombacher and Associates.
These worksheets may be photocopied for children by teachers using the workbooks in their class.

Number Sense Workbook 1

Supplementary Worksheet 36

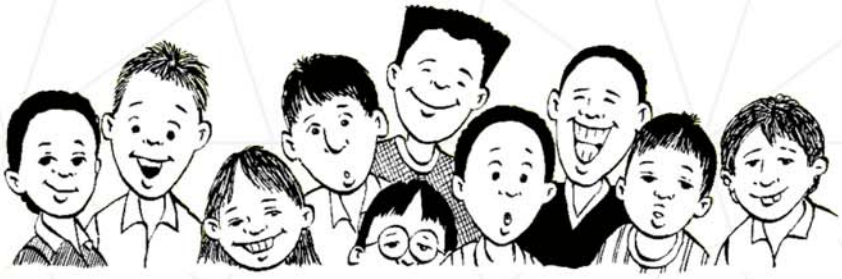

1.

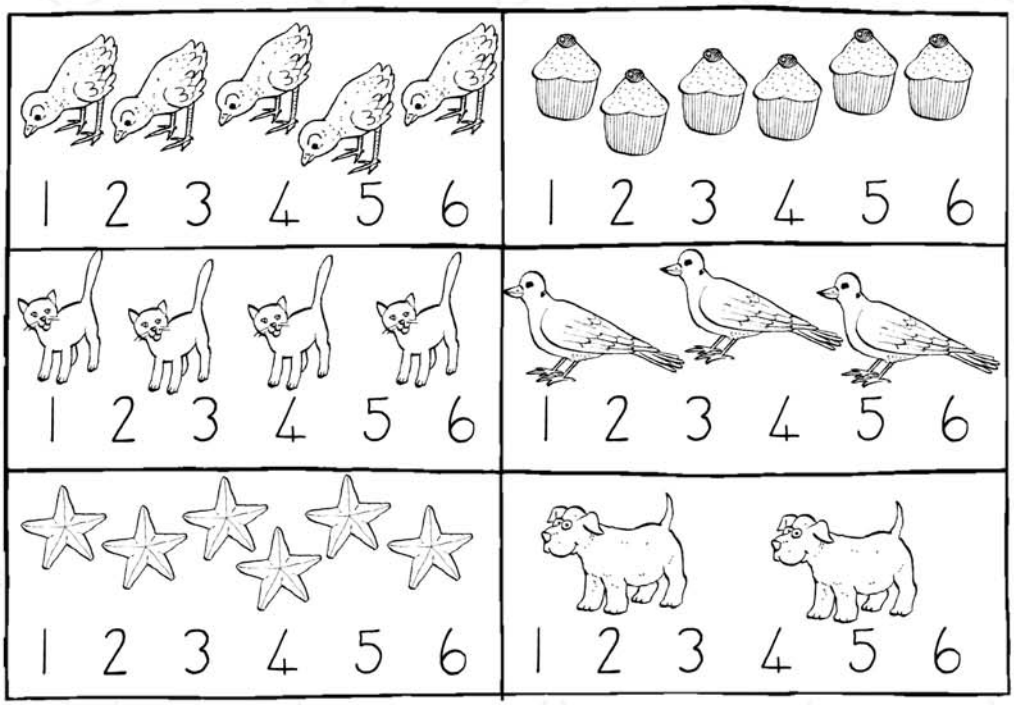

Count and circle the number.

2.

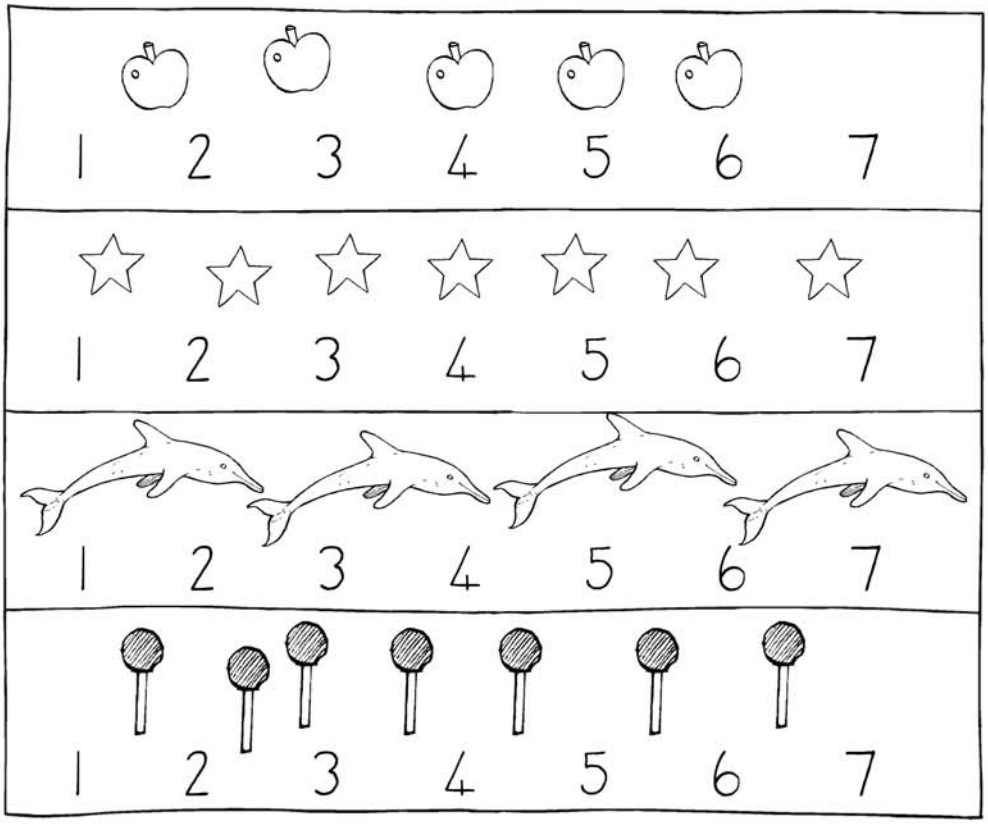

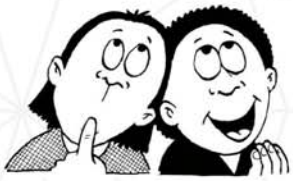

Count and circle the number.

Supplementary worksheets for use with the Number Sense Workbook Series www.numbersense.co.za
© 2014 Brombacher and Associates.
These worksheets may be photocopied for children by teachers using the workbooks in their class.

Number Sense Workbook 1

Supplementary Worksheet 37

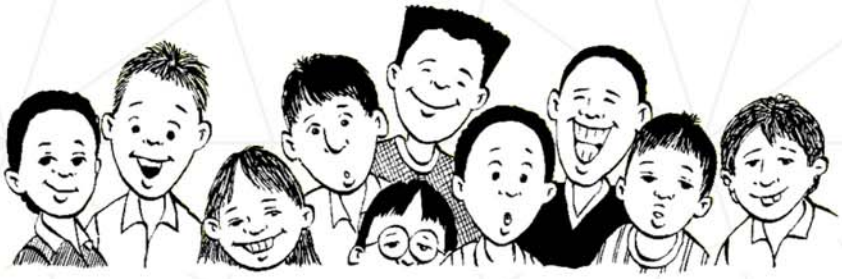

1.

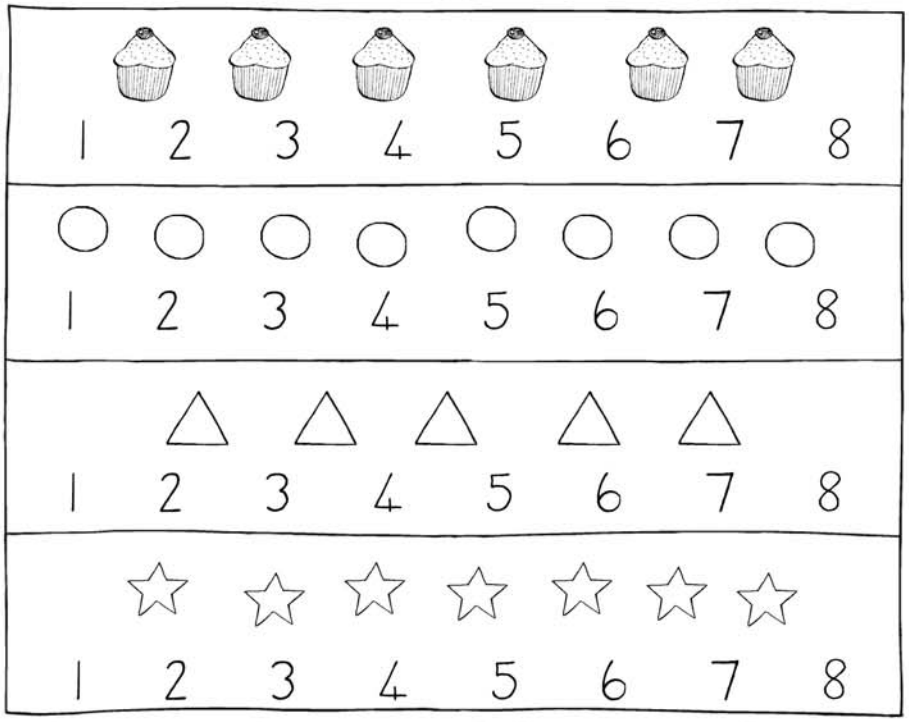

Count and circle the number.

2.

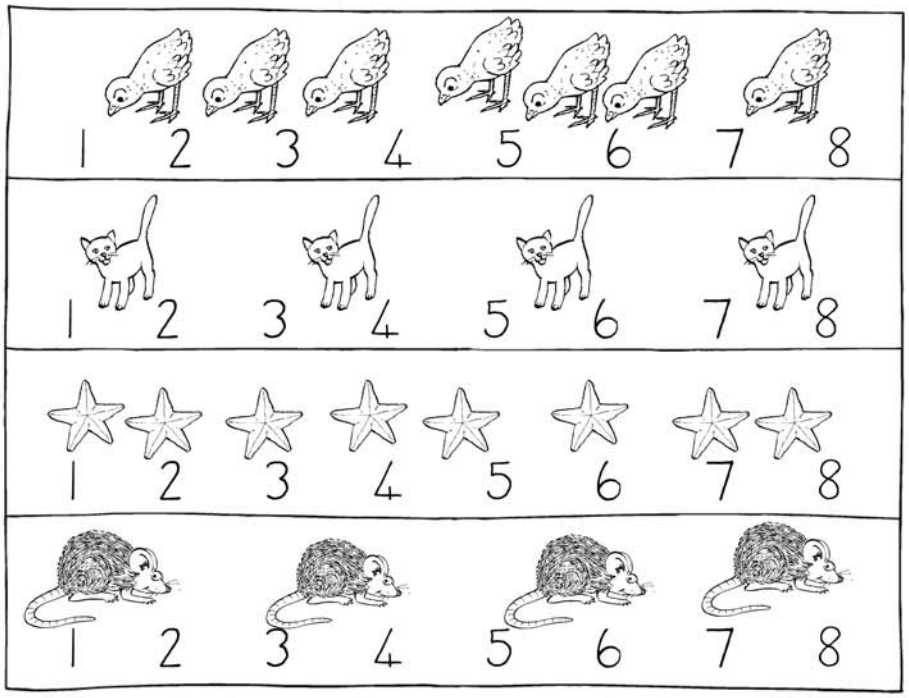

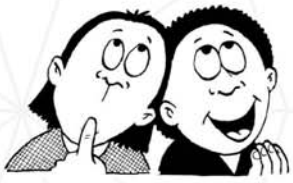

Count and circle the number.

Supplementary worksheets for use with the Number Sense Workbook Series www.numbersense.co.za
© 2014 Brombacher and Associates.
These worksheets may be photocopied for children by teachers using the workbooks in their class.

Number Sense Workbook 1

Supplementary Worksheet 38

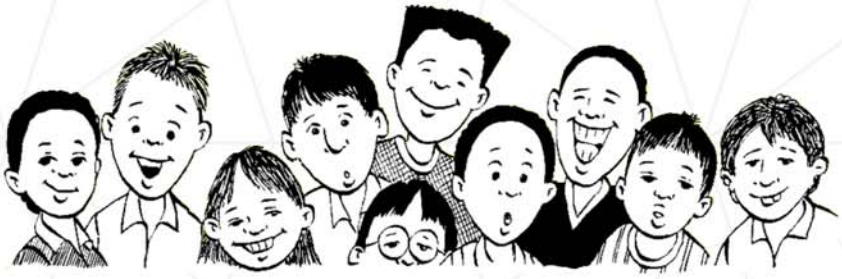

Count and write the number.

1 2 3 4 5 6 7 8 9 10

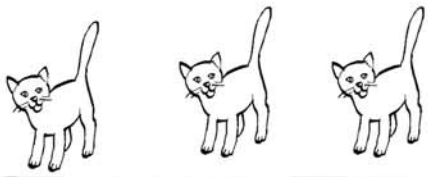	
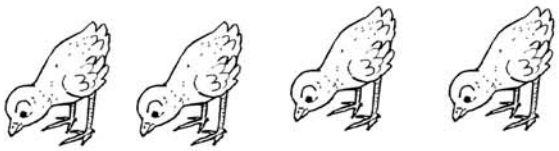	
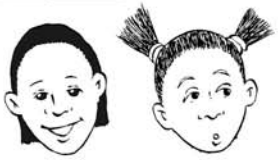	
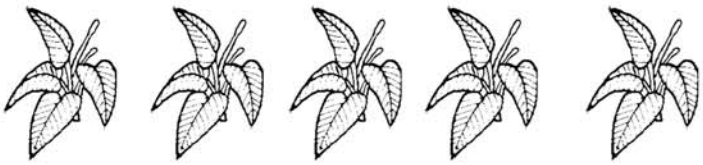	
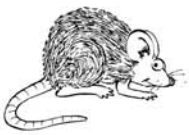	
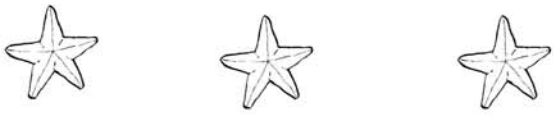	

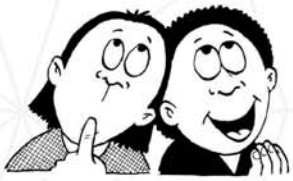

Supplementary worksheets for use with the Number Sense Workbook Series www.numbersense.co.za
© 2014 Brombacher and Associates.
These worksheets may be photocopied for children by teachers using the workbooks in their class.

Number Sense Workbook 1

Supplementary Worksheet 39

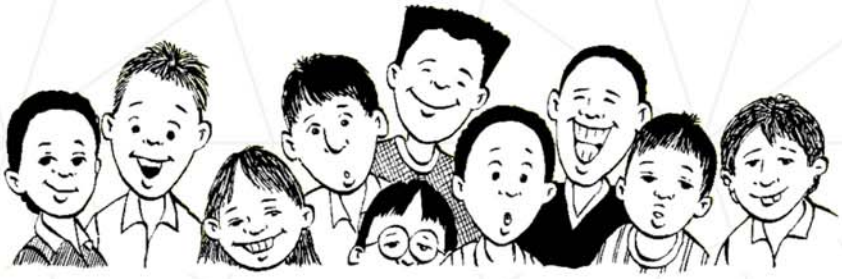

Count and write the number.

1 2 3 4 5 6 7 8 9 10

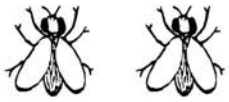	
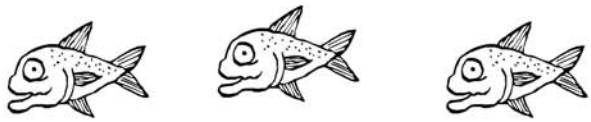	
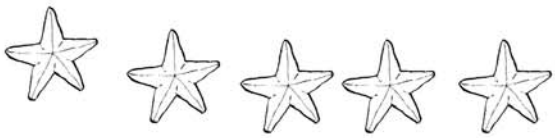	
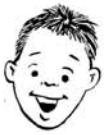	
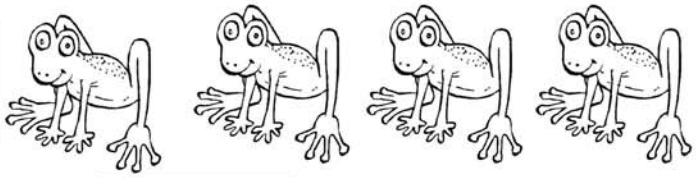	
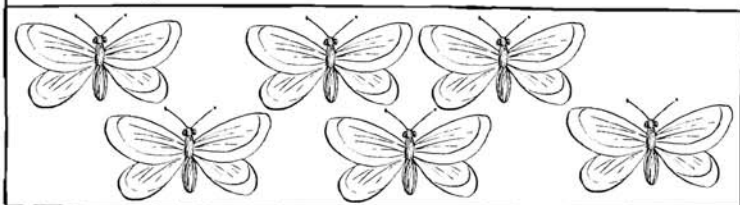	

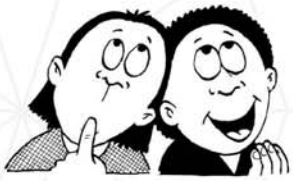

Supplementary worksheets for use with the Number Sense Workbook Series www.numbersense.co.za
© 2014 Brombacher and Associates.
These worksheets may be photocopied for children by teachers using the workbooks in their class.

Number Sense Workbook 1

Supplementary Worksheet 40

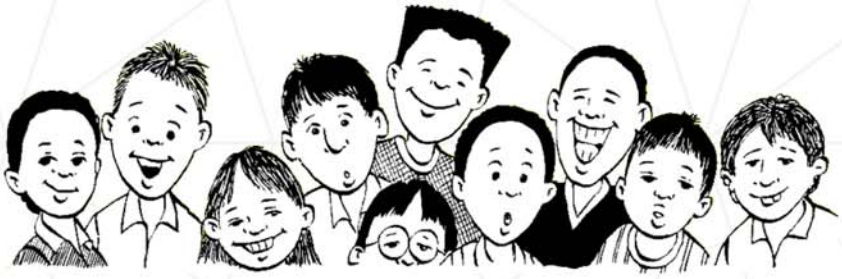

1.

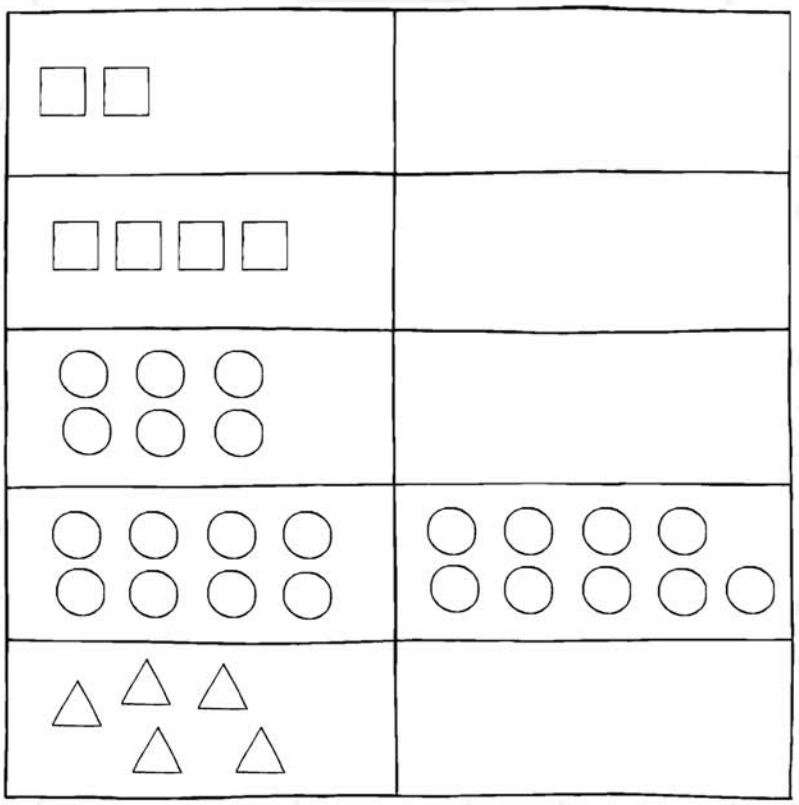

Make 1 more.

2.

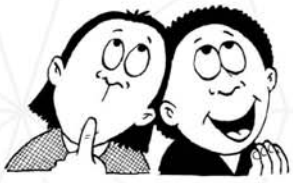

Trace.

7 7 7 7 7 7 7 7 7 7

8 8 8 8 8 8 8 8 8 8

9 9 9 9 9 9 9 9 9 9

Supplementary worksheets for use with the Number Sense Workbook Series www.numbersense.co.za
© 2014 Brombacher and Associates.
These worksheets may be photocopied for children by teachers using the workbooks in their class.